3D Shape Faces

1. Complete the table.

Shape	Name of shape	Number of flat faces	Number of curved surfaces
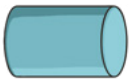			
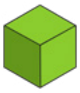			
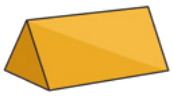			
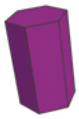			
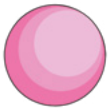			

2. Name two 3D shapes that have circular-shaped faces.

3. Name a 3D shape that has 5 faces.

Click Here for Support with using Interactive PDFs

4. Select the shapes that have more than 6 faces.

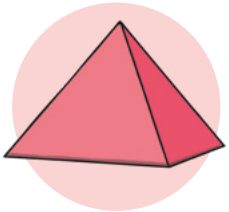

square based pyramid

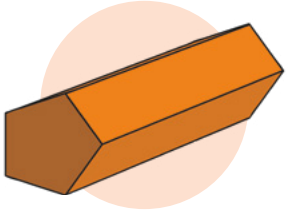

pentagonal prism

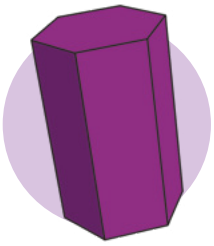

hexagonal prism

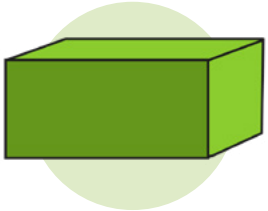

cuboid

5.

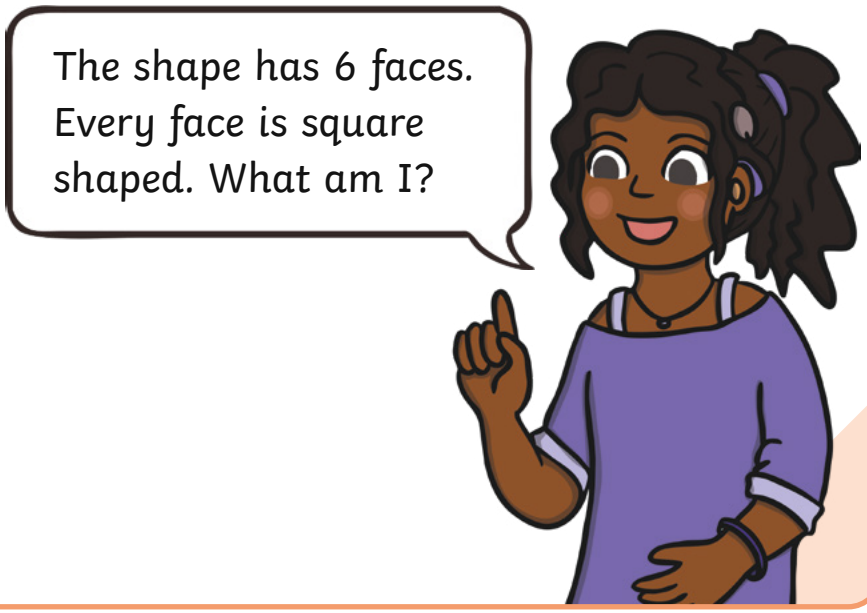

Guess the shape.

Click Here for Support with using Interactive PDFs